

¿Cuántos helados tienen Peppa y George Pig?












¿Cuántos helados tienen Peppa y George Pig?



A mathematical equation template for counting. It consists of three large empty square boxes with blue borders, connected by a minus sign and an equals sign. The minus sign is a single horizontal bar, and the equals sign consists of two horizontal bars stacked vertically.

$$\square - \square = \square$$





1

2

3

4

5

6

7

8

9

10

11

12

13

14

15

16

17

18

19

20



Material elaborado por: Tamara Rojo Martín

miradaespecial.com

